SYED AMMAL ENGINEERING COLLEGE

Approved by the AICTE, New Delhi, Govt. of Tamilnadu and Affiliated to Anna University, Chennai)
Established in 1998 - An ISO 9001:2008 Certified Institution
Dr. E.M.Abdullah Campus, Lanthai, Ramanathapuram – 623 502.
Phone: 304000, 304222, 304101 (04567)
Web: www.syedengg.ac.in, E.mail:saec@syedengg.ac.in

DEPARTMENT OF ELECTRONICS AND COMMUNICATION ENGINEERING

EC 6404
LINEAR INTEGRATED CIRCUITS
UNIT-I

BASICS OF OPERATIONAL AMPLIFIER

1. Mention the advantages of integrated circuits.

*Miniaturisation and hence increased equipment density.
*Cost reduction due to batch processing.

*Increased system reliability due to the elimination of soldered joints.
*Improved functional performance.

*Matched devices. *Increased
operating speeds.
*Reduction in power consumption.

2. Write down the various processes used to fabricate IC's using silicon planar technology.

*Silicon wafer preparation.

* Epitaxial growth

*Oxidation.

*Photolithography.

*Diffusion.

*Ion implantation.

*Isolation.

*Metallisation.

*Assembly processing and packaging.

3. What is the purpose of oxidation?

*SiO_2 is an extremely hard protective coating and is unaffected by almost all reagents.

*By selective etching of SiO_2, diffusion of impurities through carefully defined windows can be accomplished to fabricate various component.

4. Why aluminum is preferred for metallization?

*It is a good conductor.

*it is easy to deposit aluminium films using vacuum deposition.

*It makes good mechanical bonds with silicon.

*It forms a low resistance contact.

5. What are the popular IC packages available?

a. Metal can package.

b. Dual-in-line package. c. Ceramic flat package.

6. Define an operational amplifier.

An operational amplifier is a direct-coupled, high gain amplifier consisting of one or more differential amplifier. By properly selecting the external components, it can be used to perform a variety of mathematical operations.

7. List out the ideal characteristics, and draw the equivalent diagram of an OP-AMP

* Open loop voltage gain is infinity.

*Input impedance is infinity.

*Output impedance is zero.

*Bandwidth is infinity.

*Zero offset.

8. Define Virtual ground property of an OP-AMP

A virtual ground is a ground which acts like a ground. It may not have physical connection to ground. This property of an ideal op-amp indicates that the inverting and non-inverting terminals of op-amp are at the same potentials. The non-inverting input is grounded for the inverting amplifier circuit. This means that the inverting input of the op-amp is also at ground potential.

9.

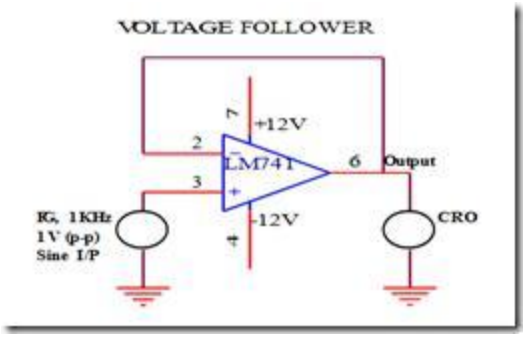

Draw the voltage follower circuit of an OP-AMP

10. Define the following parameters as applied to an op-amp:

i) Input bias current

Input bias current IB is the average of the currents that flow into the inverting and non-inverting input erminals of the op-amp.

i.e. IB = (IB1+IB2)/2

ii) Input offset current

The algebraic difference between the current into the inverting and non-inverting terminals is referred to as input offset current Iio. Mathematically it is represented as $I_{io} = |I_B - I_B|$

Where

I_{B+} is the current into the non-inverting input terminals.

I_{B-} is the current into the inverting input terminals.

iii) Input offset voltage

This is the voltage required to be amplified at the input for making output voltage to zero volts.

iv) C.M.R.R

The common mode rejection ratio (CMRR) can be defined as the ratio of differential gain to common mode gain.

CMRR = |Ad/Ac|

v) P.S.R.R

Power Supply Rejection Ratio (PSRR) is the ability of an amplifier to maintain its output voltage as its

DC power-supply voltage is varied. PSRR

= (change in Vcc)/(change in Vout)

vi) slew rate

Slew rate can be defined as the maximum rate of change of output voltage of op-amp with respect to time. It is expressed as S = (dVo / dt) max in V/Sec.

Where slew rate S = 2Π f Vm in V/Sec.

11. Why open loop op-amp configurations is not used in linear applications?

a. The open loop gain of the op-amp is very high. Therefore only the smaller signals having low frequency may be amplified accurately without distortion.

b. Open loop Voltage gain of the op-amp is not a constant voltage gain varies with changes in temperature and power supply as well as mass production techniques. This makes op-amp unsuitable for many linear applications

c. Bandwidth of most open loop op-amps is negligibly small or almost zero therefore op-amp is impractical in ac applications.

12. Determine the slew rate of the op-amp.

Slew rate can be defined as the maximum rate of change of output voltage of op-amp with respect to time. It is expressed as S = (dVo / dt) max in V/Sec.

Where slew rate S = 2Π f Vm in V/Sec.

13. What is active load? Where it is used and why?

In circuit design, an **active load** is a circuit component made up of *active devices*, such as transistors, intended to present a high small-signal impedance yet not requiring a large DC voltage drop, as would occur if a large resistor were used instead. Such large AC load impedances may be desirable, for example, to increase the AC gain of some types of amplifier.

SYED AMMAL ENGINEERING COLLEGE

Approved by the AICTE, New Delhi, Govt. of Tamilnadu and Affiliated to Anna University, Chennai)
Established in 1998 - An ISO 9001:2008 Certified Institution
Dr. E.M.Abdullah Campus, Lanthai, Ramanathapuram – 623 502.
Phone: 304000, 304222, 304101 (04567)
Web: www.syedengg.ac.in, E.mail:saec@syedengg.ac.in

DEPARTMENT OF ELECTRONICS AND COMMUNICATION ENGINEERING

16 MARK

1) What is a current mirror? Give the current mirror circuit analysis. (8) **(Nov/Dec 2009)**

2) Briefly explain the various processes involved in fabricating monolithic IC which integrates bipolar transistor, diode, capacitor and resistor. (16) **(April/May 2010)**

3) Briefly explain the design considerations in monolithic operational amplifiers. (8)

4) Explain the importance of isolation and discuss the method of isolation. (8)

5)Explain in detail the fabrication of ICs using silicon planar technology. (16)

6)Explain how a monolithic capacitor can be fabricated. (16)

7) Explain the process of photolithography. (8)

8) Compare Ion implantation with diffusion. (8)

9)Explain the fundamental of monolithic IC technology using suitable circuit? (16)

SYED AMMAL ENGINEERING COLLEGE

(Approved by the AICTE, New Delhi, Govt. of Tamilnadu and Affiliated to Anna University, Chennai)
Established in 1998 - An ISO 9001:2008 Certified Institution
Dr. E.M.Abdullah Campus, Lanthai, Ramanathapuram – 623 502.
Phone: 304000, 304222, 304101 (04567)
Web: www.syedengg.ac.in, E.mail:saec@syedengg.ac.in

DEPARTMENT OF ELECTRONICS AND COMMUNICATION ENGINEERING

UNIT-II
APPLICATIONS OF OPERATIONAL AMPLIFIERS
2mark

1. Give some applications of Comparator.

a. Zero crossing detector b. Window detector
c. Time marker generator d. Phase detector

2. What is a window detector?

A device, usually consisting of a pair of voltage comparators, in which output indicates whether the measured signal is within the voltage range bounded by two different thresholds (an "upper" threshold and a "lower" threshold).

3. List the types of comparators.

Inverting comparator

Non-inverting comparator

4. Differentiate Schmitt trigger and comparator.

A Schmitt trigger is a comparator with a small amount of positive feedback applied to create a hysteresis for the input level.

5. What are the limitations of an ideal active differentiator?

At high frequency, differentiators may become unstable and break into oscillation. The input impedance i.e. (1/ΩC1) decreases with increase in frequency, thereby making the circuit sensitive to high frequency noise.

6. How does the precision rectifier differ from the conventional rectifier?

These rectifiers are used to rectify very small voltages or currents for which the diode never gets forward biased in the conventional one. i.e. voltage or currents are always less than 7V which can not be rectified by normal rectifiers. This rectifier doesn't give any kind of drop in output since diodes are previously biased using op-amp.

7. What are the advantages of active filters over the passive filters?

Active filters use amplifying elements, especially op amps, with resistors and capacitors in their feedback loops, to synthesize the desired filter characteristics. Active filters can have high input impedance, low output impedance, and virtually any arbitrary gain. They are also usually easier to design than passive filters. Possibly their most important attribute is that they lack inductors, thereby reducing the problems associated with those components.

8.

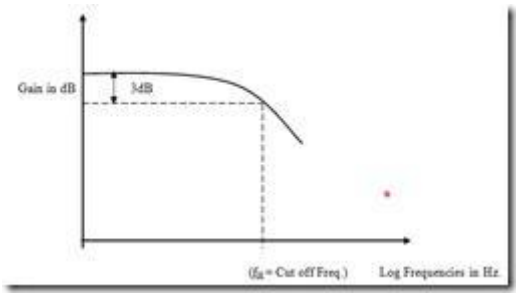

Draw the freq. response of the LPF.

10. What is an antilog amplifier? Draw the circuit of an antilog amplifier.

Antilog amplifier is a decoding circuit to convert a logarithmically encoded signal back to the real signal.

11. What is a V to C convertor?

A transconductance amplifier (gm amplifier) puts out a current proportional to its input voltage. In network analysis, the transconductance amplifier is defined as a voltage controlled current source (VCCS) .

For direct current, transconductance is defined as follows:

$$g_m = \frac{\Delta I_{\text{out}}}{\Delta V_{\text{in}}}$$

12.

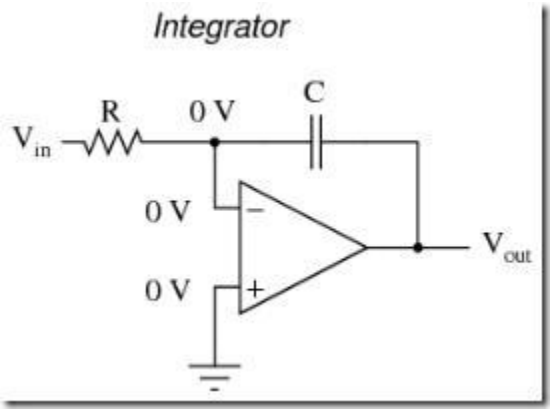

Draw the circuit of an integrator.

13. Why integrators are preferred over differentiators in analog computers?

Integrators are more linear than the differentiators and the integrators reduce the power consumption than the high pass filter.

PART-B

1. With neat sketch explain the operation of a 3 op-amp instrumentation amplifier. (16) **(Nov/Dec 2014)**

2. Explain the operation of precision full wave rectifier with neat sketch. (16) **(Nov/Dec 2014)**

3. With a neat circuit, explain the operation of Schmitt trigger. (16) **(Nov/Dec 2008)**

4. With neat diagram explain logarithmic amplifier and antilogarithmic amplifier. (16) **(May/ June 2014)**

5. With neat diagram explain the application of op-amp as precision rectifier, clipper and clamper. (16) **(May/ June 2014)**

6. a) Sketch the basic circuit using op-amp to perform the mathematical operation of differentiation and explain. What are the limitations of an ordinary op-amp differentiator? Draw and explain the circuit of a practical differentiator that will eliminate these limitations. (8) **(May/June 2012)**

b) Draw and explain the circuit of a voltage to current converter if the load is (i) floating (4) (ii) Grounded (4) **(May/June 2012)**

7. a) Explain the working of an op-amp based Schmitt trigger circuit? (8) **(May/June 2012), (Nov/Dec 2011)**

b) Design an op-amp based second order active low pass filter with cut off frequency 2KHz. (8) **(May/June 2012)**

8. a) Explain log amplifier. Using log amplifiers construct a multiplier circuit. (8) **(Nov/Dec 2009)**

b) What is an active integrator? Explain the working of an active integrator. (8) **(Nov/Dec 2009)**

9. a) With a neat circuit diagram explain the working of op-amp based sine wave oscillator. (8) **(Nov/Dec 2009)**

b) Design an instrumentation amplifier whose gain can be varied continuously over the range $1 \leq A \leq 1000$. Assume all other relevant details.(8) **(Nov/Dec 2009)**

10. Draw the circuit diagram of op-amp differentiator, integrator and derive an expression for the output in terms of the input. (16)

11. a) Design an op-amp based second order active low pass filter with cut off frequency 2KHz. (8) **(Nov/Dec 2011)**

12. With the help of circuits and necessary equations, explain how log and antilog computations are performed using IC 741. (16) **(Nov/Dec 2014)**

13. Explain in detail about voltage series feedback amplifier. (16)

14. Derive the gain of inverting and non-inverting. (16)

15. Explain and derive the condition for DC-characteristics of an operational amplifier. (16)

SYED AMMAL ENGINEERING COLLEGE
(Approved by the AICTE, New Delhi, Govt. of Tamilnadu and Affiliated to Anna University, Chennai)
Established in 1998 - An ISO 9001:2008 Certified Institution
Dr. E.M.Abdullah Campus, Lanthai, Ramanathapuram – 623 502.
Phone: 304000, 304222, 304101 (04567)
Web: www.syedengg.ac.in, E.mail:saec@syedengg.ac.in

DEPARTMENT OF ELECTRONICS AND COMMUNICATION ENGINEERING

UNIT III

ANALOG MULTIPLIER AND PLL

1. List out the blocks of PLL.

a. Phase detector/comparator

b. Low pass filter

c. Error amplifier

d. Voltage controlled oscillator

2. Define the following terms related to PLL, a) Capture range

The range of frequencies over which the PLL can acquire lock with an input signal is called the capture range. It

is expressed as a percentage of the VCO free running frequency.

b) Lock range

The range of frequencies over which the PLL can maintain lock with the incoming signal is called the lock-in range or tracking range. It is expressed as a percentage of the VCO free running frequency.

3. Write the expression of a) capture range

b) lock range

Lock in range $\Delta fL = +/- 7.8 fo / V$

fo is free running frequency

Capture range = +/- = [ΔfL / (2*∏*R*C)] 1/2

4. Define voltage to frequency conversion factor of VCO.

Voltage to Frequency conversion factor is defined as,

Kv= Δfo / ΔVc = 8fo /Vcc

where, **ΔVc is** the modulation voltage required to produce the frequency shift **Δfo**

5. Mention the applications of analog multipliers.

1. Voltage squarer
2. Frequency doubler
3. Voltage divider
4. Square rooter
5. Phase angle detector
6. Rectifier

6. List out the applications of PLL.

a. Frequency multiplication/division

b. Frequency translation c. AM detection

d. FM demodulation

e. FSK demodulation.

7. Define phase transfer conversion coefficient of PLL.

The covertion ratio Kd of phase detector is given by

Kd = Vcc/π

8. Briefly write on frequency synthesizers.

A frequency synthesizer is an electronic system for generating any of a range of frequencies from a single fixed time base or oscillator. They are found in many modern devices, including radio receivers, mobile telephones, radiotelephones, walkie-talkies, CB radios, satellite receivers, GPS systems, etc. A frequency synthesizer can combine frequency multiplication, frequency division, and frequency mixing (the frequency mixing process generates sum and difference frequencies) operations to produce the desired output signal.

9. Explain how a frequency doubler can be realized using analog multiplier.

The multiplication of two sine waves of the same frequency, but of possibly different amplitudes and phase allows doubling a frequency using an analog multiplier.

10. What is a compander IC?

The term companding means compressing and expanding. In a communication system, the audio signal is compressed in the transmitter and expanded in the receiver. Examples: LM 2704- LM 2707; NE 570/571.

11. What is a peak detector?

A peak detector is a series connection of a diode and a capacitor outputting a DC voltage equal to the peak value of the applied AC signal.

SYED AMMAL ENGINEERING COLLEGE

(Approved by the AICTE, New Delhi, Govt. of Tamilnadu and Affiliated to Anna University, Chennai)
Established in 1998 - An ISO 9001:2008 Certified Institution
Dr. E.M.Abdullah Campus, Lanthai, Ramanathapuram – 623 502.
Phone: 304000, 304222, 304101 (04567)
Web: www.syedengg.ac.in, E.mail:saec@syedengg.ac.in

DEPARTMENT OF ELECTRONICS AND COMMUNICATION ENGINEERING

PART-B

1. Describe the working principle of a analog multiplier using emitter coupled transistor pair. (16) **(Nov/Dec 2014)**

2. a) With neat diagram describe the AM detection using PLL. (8) **(Nov/Dec 2014)**

b) With neat diagram describe the FM detection using PLL. (8) **(Nov/Dec 2014)**

3. a) Explain PLL used as an AM Detection. (8) **(Nov/Dec 2008)**

b) Explain how frequency multiplication is done using PLL. (8) **(Nov/Dec 2008)**

4. a) With a neat sketch, explain the working of variable transconductance multiplier. (10) **(Nov/Dec 2008), (April/May 2010)**

b) Write short notes on frequency synthesizer. (6) **(Nov/Dec 2008), (Nov/Dec 2009)**

5. Explain the working of analog multiplier using emitter coupled transistor pair. Discuss the application of analog multiplier IC. (16) **(May/ June 2014)**

6. Explain the application of PLL as AM detection FM detection and FSK demodulation. (16) **(May/ June 2014)**

7. a) List and define the various performance parameters of a multiplier IC. (6) **(May/June 2012)**

b) How the multiplier is used as voltage divider? (5) **(May/June 2012)** c) How the multiplier is used as frequency doubler? (5) **(May/June 2012)**

8. Explain with neat block diagrams, how PLL is used as (i) AM Detector (5) (ii) FM Detector (5) (iii) Frequency synthesizer (6) **(May/June 2012)**

9. Explain Gilbert multiplier cell. Under what condition the Gilbert multiplier cell work as a modulator. (16) **(Nov/Dec 2009)**

10. a) Explain the working of voltage controlled oscillator.(8) **(Nov/Dec 2009), (April/May 2010)**

11. Explain the working of an instrumentation amplifier with a circuit. Give its characteristics and applications (16)

12. Explain the working of any one of sinusoidal oscillators. (16)

13. Explain the working of Schmitt trigger. (16)

14. Explain the R-2R ladder type DAC. (16)

15. Explain how a comparator can be used as a zero crossing detector.(16)

16. Draw the circuit of a first order and second order butter worth active low pass filter and derive its transfer functions. (16)

SYED AMMAL ENGINEERING COLLEGE

(Approved by the AICTE, New Delhi, Govt. of Tamilnadu and Affiliated to Anna University, Chennai)
Established in 1998 - An ISO 9001:2008 Certified Institution
Dr. E.M.Abdullah Campus, Lanthai, Ramanathapuram – 623 502.
Phone: 304000, 304222, 304101 (04567)
Web: www.syedengg.ac.in, E.mail:saec@syedengg.ac.in

DEPARTMENT OF ELECTRONICS AND COMMUNICATION ENGINEERING

UNIT-IV

ANALOG TO DIGITAL AND DIGITAL TO ANALOG CONVERTERS

1. Explain the operation of basic sample and hold circuit.

A typical sample and hold circuit stores electric charge in a capacitor and contains at least one fast FET switch and at least one operational amplifier. To sample the input signal the switch connects the capacitor to the output of a buffer amplifier. The buffer amplifier charges or discharges the capacitor so that the voltage across the capacitor is practically equal, or proportional to, input voltage. In hold mode the switch disconnects the capacitor from the buffer. The capacitor is invariably discharged by its own leakage currents and useful load currents, which makes the circuit inherently volatile, but the loss of voltage (*voltage droop*) within a specified hold time remains within an acceptable error margin.

2. State the advantages and applications of sample and hold circuits.

A sample and hold circuit is one which samples an input signal and holds on to its last sampled value until the input is sampled again. This circuit is mainly used in digital interfacing, analog to digital systems, and pulse code modulation systems.

3. List the drawbacks of binary weighted resistor technique of D/A conversion. a) Wide range of resistor values needed

b) Difficulty in achieving and maintaining accurate ratios over a wide range of variations

4. What is the advantage and disadvantages of flash type ADC?

Flash type ADC is the fastest as well as the most expensive.

The disadvantage is the number of comparators needed almost doubles for each added bit (For a n-bit convertor 2(n-1) comparators, 2n resistors are required).

5. The basic step of a 9 bit DAC is 10.3 mV. If 000000000 represents 0Volts, what is the output for an input of 101101111?

The output voltage for input of 101101111 is

= 10.3 mV (1*28+0*27+1*26+1*25+0*24+1*23+1*22+1*21+1*20)

= 10.3 * 10-3 * 367 = 3.78 V

6. Find the resolution of a 12 bit DAC converter.

Resolution (volts) = VFS/(212-1) = I LSB increment

VFS – Full scale voltage

7. What are the advantages and disadvantages of R-2R ladder DAC.

Advantages:

a) Easier to build accurately as only two precision metal films are required.

b) Number of bits can be expanded by adding more sections of same R/2R values.

Disadvantage:

a) In this type of DAC, when there is a change in the input, changes the current flow in the

resistor which causes more power dissipation which creates non-linearity in DAC.

8. Define start of conversion and end of conversion.

Start of Conversion in ADC (SOC): This is the control signal for start of conversion which initiates A/D conversion process.

End of Conversion in ADC (EOC): This is the control signal which is activated when the conversion is completed.

9. What are the types of ADC and DAC.

Types of ADC:

1. Flash (comparator) type converter
2. Counter type converter
3. Tracking or servo converter
4. Successive approximation type converter

Types of DAC:

1. Weighted resistor DAC
2. R-2R Ladder
3. Inverted R-2R Ladder

10. What is the difference between direct ADC and integrating type ADC.

a) The integrating type of ADC's do not need a sample/Hold circuit at the input.

b) It is possible to transmit frequency even in noisy environment or in an isolated form.

11. Define following performance parameters of D/A converters: (8)

a) Resolution

The resolution of a converter is the smallest change in voltage which may be produced at the

output or input of the converter.

Resolution (in volts)= VFS/2n-1=1 LSB increment. The resolution of an ADC is defined as the smallest change in analog input for a one bit change at the output.

b) Accuracy

Absolute accuracy:

It is the maximum deviation between the actual converter output & the ideal converter output.

Relative accuracy:

It is the maximum deviation after gain & offset errors have been removed.

The accuracy of a converter is also specified in form of LSB increments or % of full scale voltage.

c) Monotonicity

A monotonic DAC is one whose analog output increases for an increase in digital input.

d) Conversion time

It is defined as the total time required to convert an analog signal into its digital output. It depends on the conversion technique used & the propagation delay of circuit components.

The conversion time of a successive approximation type ADC is given by

T(n+1)

where T---clock period Tc---
conversion time n----no. of bits

PART-B

1. a) Describe the working of a weighted resistor type DAC. (8) **(Nov/Dec 2014)**

b) Describe the working of a R-2R type DAC. (8) **(Nov/Dec 2014)**

2. With neat sketch explain the working of a flash type ADC. (16) **(Nov/Dec 2014)**

3. a) Explain the working of Dual scope ADC. (8) **(Nov/Dec 2008)**

b) With a neat circuit explain the operation of a binary weighted resistor D/A converter. (8) **(Nov/Dec 2008)**

4. a) Write note on Analog switches.(6)

b) Explain Delta modulation. What are its advantages and disadvantages. (10) **(Nov/Dec 2008)**

5. Explain weighted resistor type and R-2R ladder type DAC. (16) **(May/ June 2014)**

6. Explain Flash type, single slope type and dual slope type ADC. (16) **(May/ June 2014)**

7. a) Explain the following types of electronic switches used in D/A converter with suitable diagrams: (i) Totem pole MOSFET switch(4)

(ii) CMOS inverter as a switch(4) **(May/June 2012)** b) Explain the working of R-2R ladder DAC by taking example of a 3-bit DAC circuit. Sketch the corresponding equivalence circuits and hence obtain the equation for output. (8) **(May/June 2012)**

8. a) With neat circuit diagram and waveform of output, explain the working of dual slope A/D converter. (10) **(May/June 2012)**

b) Give a table of comparison of Flash, Dual slope and successive-approximation ADCs in terms of parameters like speed, accuracy, resolution, input-hold-time. (6) **(May/June 2012)**

9. a) What is an analog switch? Explain its role in high speed sampling and hold circuits. (8) **(Nov/Dec 2009)**

b) Write short notes on voltage to time converters. (8) **(Nov/Dec 2009)**

10. a) Explain the working of single slope ADC. (8) **(Nov/Dec 2009)**

b) Explain the working of inverted R-2R ladder type D/A converter. (8) **(Nov/Dec 2009), (April/May 2010), (Nov/Dec 2010)**

11. a) Explain the working of success approximation ADC. (8) **(April/May 2010)**

b) What is sample and hold circuit? Briefly explain its construction and application. (8) **(April/May 2010)**

12. Explain the functional block diagram of 555timer. (16)

13. Explain working of PLL using appropriate block diagram and explain any one application of the same. (16)

14. Draw the block diagram of an Astable multivibrator using 555timer and derive an expression for its frequency of oscillation. (16)

15. write short notes on i) capture range (6) ii) Lock in range (6) iii) Pull in time (6)

SYED AMMAL ENGINEERING COLLEGE

(Approved by the AICTE, New Delhi, Govt. of Tamilnadu and Affiliated to Anna University, Chennai)
Established in 1998 - An ISO 9001:2008 Certified Institution
Dr. E.M.Abdullah Campus, Lanthai, Ramanathapuram – 623 502.
Phone: 304000, 304222, 304101 (04567)
Web: www.syedengg.ac.in, E.mail:saec@syedengg.ac.in

DEPARTMENT OF ELECTRONICS AND COMMUNICATION ENGINEERING

UNIT-V

SPECIAL FUNCTION INTEGRATED CIRCUITS

1. What are the operating modes of a 555 timer?

a. Monostable mode

b. Astable mode

2. List out the applications of 555 timer?

a. Oscillator

b. pulse generator

c. ramp and square wave generator d. mono-shot multivibrator

e. burglar alarm

f. traffic light control.

3. Define sink current and source current?

Sink current: When the output is low, the load current that flows through the load connected between Vcc and o/p terminal is called sink current.

Source current: When the output is high, the load current that flows through the load connected between ground and o/p terminal is called source current.

4. Define normally ON load and normally OFF load?

Normally ON load: The load connected between VCC and output terminal.
Normally OFF load: The load connected between output terminal and ground.

5. What is the use of reset pin of 555 timer?

This is an interrupt for the timing device when pin 4 is grounded, it stops the working of device and makes it off.

6. What is the purpose of control voltage pin (5) of 555 timer?

This pin is the inverting input terminal of comparator. This is reference level for comparator with which threshold is compared. If reference level is other than 2/3 VCC, then external input is to be given to pin 5. Pulse width modulation is possible due to pin 5.

7. List out the major blocks of 555 timer functional diagram?

The IC 555 timer combines the following elements.

1) A relaxation oscillator
2) RS flip-flop
3) Two comparators
4) Discharge transistor

8. Define duty cycle?

It is defined as the ratio of on time to the total time of one cycle. D = W/ T W – time for output is high = TON

T – total time of one cycle.

9. Write the expression for pulse width of 555 timer in monostable mode?

Pulse width W = 1.1 RC seconds

R – resistor in ohms, C – capacitor in farads

10. Write the expression for total time period of 555 timer in astable mode?

T = 0.693 (RA + 2 RB) C seconds

11. What is the frequency of oscillation of free running mode of 555 timer?

F = 1.44/ (RA + 2 RB) C Hz

12. List out the applications of 555 timer in astable mode.

a. missing pulse detector b. Linear ramp generator c. Frequency divider

d. Pulse width modulation.

13. List out the applications of 555 timer in monostable mode.

a. FSK generator

b. Pulse-position modulator

14. Define voltage regulators and give the types?

A voltage regulator is an electronic circuit that provides a stable dc voltage independent of the load current, temperature, and ac line voltage

variations.

The classification of voltage regulators: *Series / Linear regulators

*Switching regulators.

15. What do you mean by linear voltage regulators?

Series or linear regulator uses a power transistor connected in series between the unregulated dc input and the load and it conducts in the linear region .The output voltage is controlled by the continuous voltage drop taking place across the series pass transistor.

16. Define switched voltage regulators?

Switching regulators are those which operate the power transistor as a high frequency on/off switch, so that the power transistor does not conduct current continuously. This gives improved efficiency over series regulators.

17. What are the advantages of adjustable voltage regulators over the fixed voltage regulators?

i) Improved line and load regulation by a factor of 10 or more.

ii) Because of the improved overload protection, greater load current can be drawn.

iii) Improved reliability.

18. List out the parameters related to the fixed voltage regulators?

1) Line regulation

2) Load regulation

3) Ripple rejection

4) Output impedance

5) Maximum power dissipation

6) Rated output current

19. Define dropout voltage of a fixed voltage regulator?

It is the minimum voltage that must exist between input and output terminals. For most of regulators, it is 2 to 3 volts.

20. What is an opto-coupler IC? Give examples.

Opto-coupler IC is a combined package of a photo-emitting device and a photosensing device.

Examples for opto-coupler circuit : LED and a photo diode, LED and photo transistor, LED and Darlington.

Examples for opto-coupler IC : MCT 2F , MCT 2E .

21. Mention the advantages of opto-couplers.

*Better isolation between the two stages.

*Impedance problem between the stages is eliminated. *Wide frequency response.

*Easily interfaced with digital circuit.

*Compact and light weight.

*Problems such as noise, transients, contact bounce,.. are eliminated.

22. What is an isolation amplifier?

An isolation amplifier is an amplifier that offers electrical isolation between its input and output terminals.

PART-B

1. Describe the working of a Astable multivibrator using op-amp. (16) **(Nov/Dec 2014)**

2. Explain the operation of a switching regulator with neat diagram. (16) **(Nov/Dec 2014)**

3. What are the various blocks that form a Basic Voltage Regulator. Explain the series and shunt voltage regulator. List advantages of IC voltage regulators. (16) **(Nov/Dec 2008)**

4. a) Discuss the operation of IC 555 as a monostable multivibrator. Draw the waveform and explain. (8) **(Nov/Dec 2008)**

b) Draw the functional block diagram of switching regulator and explain. (8) **(Nov/Dec 2008)**

5. With neat diagram explain IC 723 general purpose regulator. (16) **(May/ June 2014)**

6. Explain in detail voltage to frequency and frequency to voltage converters. (16) **(May/ June 2014)**

7. Sketch the functional block diagram of the following and explain their working principle:
(i) IC 555 Timer (8) **(May/June 2012)**
(ii) General purpose voltage regulator IC 723 (8) **(May/June 2012)**

8. a) With neat diagram, explain the working principle of isolation amplifier. (8) **(May/June 2012)**

b) With neat diagram, explain the principle of operation of opto-couplers. (8) **(May/June 2012)**

9. a) Explain the function of video amplifier IC. (8) **(Nov/Dec 2009)**

b) With a neat functional block diagram explain switched capacitor filter IC.(8) **(Nov/Dec 2009)**

10. Explain the working of 555 Timer in astable mode. Using the same IC design a circuit to toggle an led with one second delay between on and off time repeatedly (16) **(Nov/Dec 2009)**

11. a) How is voltage regulators classified? Explain a series voltage regulator. (8) **(April/May 2010)**

b) What is an opto-coupler? Briefly explain its characteristics. (8) **(April/May 2010)**

12. Describe the working of IC723 voltage regulator and explain the importance of current limiting techniques. (16) **(Nov/Dec 2010)**

13. a) How can a current drive capability be increased while using three terminal voltage regulators? (8)

14. Explain i) Oscillation amplifier. ii) Voltage regulator (16)

15. Draw and explain the functional block diagram of a 723 regulator. (16)

16. Draw the block diagram of the function generator in IC 8038 (or) any other equivalent and explain its operation. (16)

17. Write an explanatory note on opto-couplers. (16)

SYED AMMAL ENGINEERING COLLEGE

(Approved by the AICTE, New Delhi, Govt. of Tamilnadu and Affiliated to Anna University, Chennai)

Established in 1998 - An ISO 9001:2008 Certified Institution

Dr. E.M.Abdullah Campus, Lanthai, Ramanathapuram – 623 502.

Phone: 304000, 304222, 304101 (04567)

Web: www.syedengg.ac.in, E.mail:saec@syedengg.ac.in

DEPARTMENT OF ELECTRONICS AND COMMUNICATION

Prepared By:
S.MURUGESWARI/AP & P.BANUPRIYA/AP, Dept of ECE